4.NBT.3

Round the number to the underlined place value.

62,251

1

2014©Kathleen & Mande'

4.NBT.3

Round this number to the nearest hundred.

345,762

2

2014©Kathleen & Mande'

4.NBT.3

Use a number line to round to the nearest thousand.

5,361

3

2014©Kathleen & Mande'

4.NBT.3

Which number rounded to the nearest thousand is **8,000**?

A. 7,435 B. 7,499
C. 7,782 D. 8,782

4

2014©Kathleen & Mande'

4.NBT.3

Round the number to the underlined place value.

393,056

5

2014©Kathleen & Mande'

4.NBT.3

Round this number to the nearest ten thousand.

173,294

6

2014©Kathleen & Mande'

4.NBT.3

Use a number line to round to the nearest hundred.

481

7

2014©Kathleen & Mande'

4.NBT.3

Which number rounded to the nearest hundred is **3,600**?

A. 3,624 B. 3,658
C. 3,684 D. 3,735

8

2014©Kathleen & Mande'

4.NBT.3

Round the number to the underlined place value.

83,244

9

2014©Kathleen & Mande'

4.NBT.3

Round this number to the nearest <u>million</u>.

5,123,789

10

2014©Kathleen & Mande'

4.NBT.3

Use a number line to round to the nearest ten thousand.

46,593

11

2014©Kathleen & Mande'

4.NBT.3

Which number rounded to the nearest ten thousand is **20,000** ?

A. 13,698 B. 18,420
C. 25,400 D. 27,328

12

2014©Kathleen & Mande'

4.NBT.3

Round the number to the underlined place value.

17,849

13

2014©Kathleen & Mande'

4.NBT.3

Round this number to the nearest <u>hundred thousand</u>.

289,125

14

2014©Kathleen & Mande'

4.NBT.3

Use a number line to round to the nearest ten.

678

15

2014©Kathleen & Mande'

4.NBT.3

Which number rounded to the nearest thousand is

5,000?

A. 4,138 B. 4,398

C. 4,499 D. 4,503

16

2014©Kathleen & Mande'

4.NBT.3

Round the number to the underlined place value.

8,504,113

17

2014©Kathleen & Mande'

4.NBT.3

Round this number to the nearest thousand.

23,389

18

2014©Kathleen & Mande'

4.NBT.3

Use a number line to round to the nearest hundred.

3,232

19

2014©Kathleen & Mande'

4.NBT.3

Which number rounded to the nearest thousand is

34,000

A. 33,267 B. 33,425
C. 34,238 D. 34,529

20

2014©Kathleen & Mande'

4.NBT.3

Round the number to the underlined place value.

791,345

21

2014©Kathleen & Mande'

4.NBT.3

Round this number to the nearest <u>ten thousand</u>.

66,095

22

2014©Kathleen & Mande'

4.NBT.3

Use a number line to round to the nearest thousand.

14,825

23

2014©Kathleen & Mande'

4.NBT.3

Which number rounded to the nearest hundred is **13,700**?

A. 13,623 B. 13,675
C. 13,768 D. 13,841

24

2014©Kathleen & Mande'

4.NBT.3

Round the number to the underlined place value.

2,389,107

25

2014©Kathleen & Mande'

4.NBT.3

Round this number to the nearest ten.

15,418

26

2014©Kathleen & Mande'

4.NBT.3

Use a number line to round to the nearest ten thousand.

78,145

27

2014©Kathleen & Mande'

4.NBT.3

Which number rounded to the nearest ten is

580 ?

A. 584 B. 586

C. 588 D. 591

28

2014©Kathleen & Mande'

4.NBT.3

Round the number to the underlined place value.

37,098

29

2014©Kathleen & Mande'

4.NBT.3

Round this number to the nearest <u>hundred</u>.

8,531

30

2014©Kathleen & Mande'

4.NBT.3

Use a number line to round to the nearest ten.

356

31

2014©Kathleen & Mande'

4.NBT.3

Which number rounded to the nearest hundred is **9,300**?

A. 9,236 B. 9,278
C. 9,359 D. 9,381

32

2014©Kathleen & Mande'

Name _____

4.NBT.3 Rounding Task Cards

1.	2.	3.	4.
5.	6.	7.	8.
9.	10.	11.	12.
13.	14.	15.	16.
17.	18.	19.	20.
21.	22.	23.	24.
25.	26.	27.	28.
29.	30.	31.	32.

2014©Kathleen & Mande'